MHIS136

Chaps. 15 (variant qualities)

NAME _____

I. Write the following chords in root position on the treble staff using the appropriate accidentals.

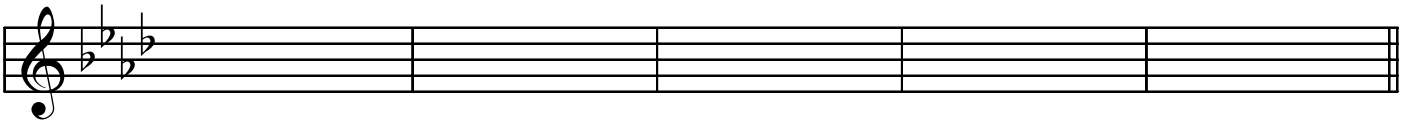

f: v ii VII IV vi°

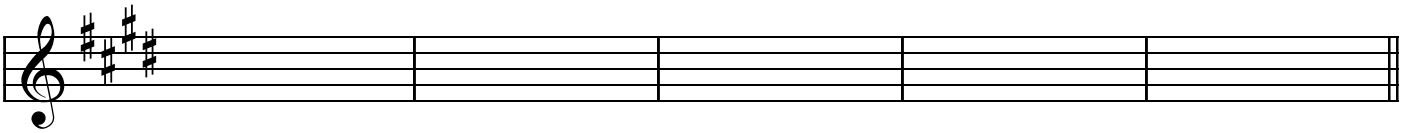

c#: IV ii VII v vi°

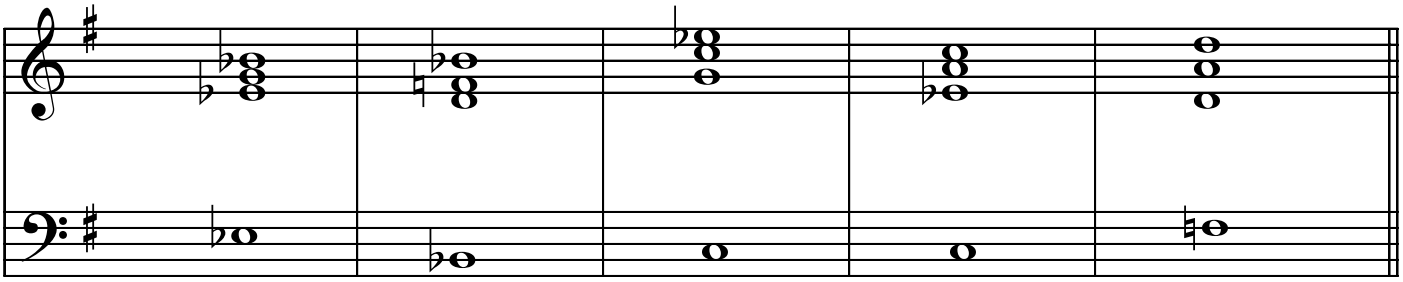

Analyze the following modally borrowed chords. Include lead sheet symbol and roman numerals with inversion.

G:

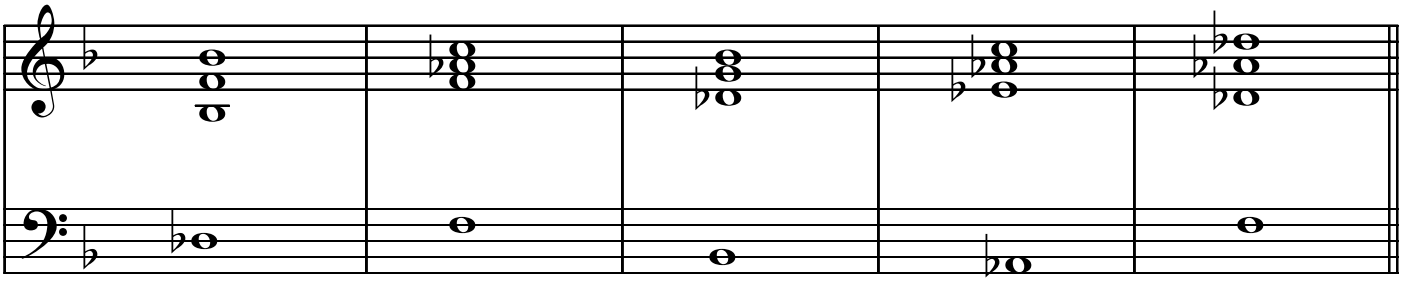

F: